DAYANAND ANGLO VEDIC PUBLIC SCHOOL, AIROLI
UNIT I
WORKSHEET NO. 2
YEAR – 2024-25

NAME: _____ DATE: / / 2024
CLASS: SR.KG. DIV: _____
ROLL NO: _____ SUBJECT: Maths

Q.1

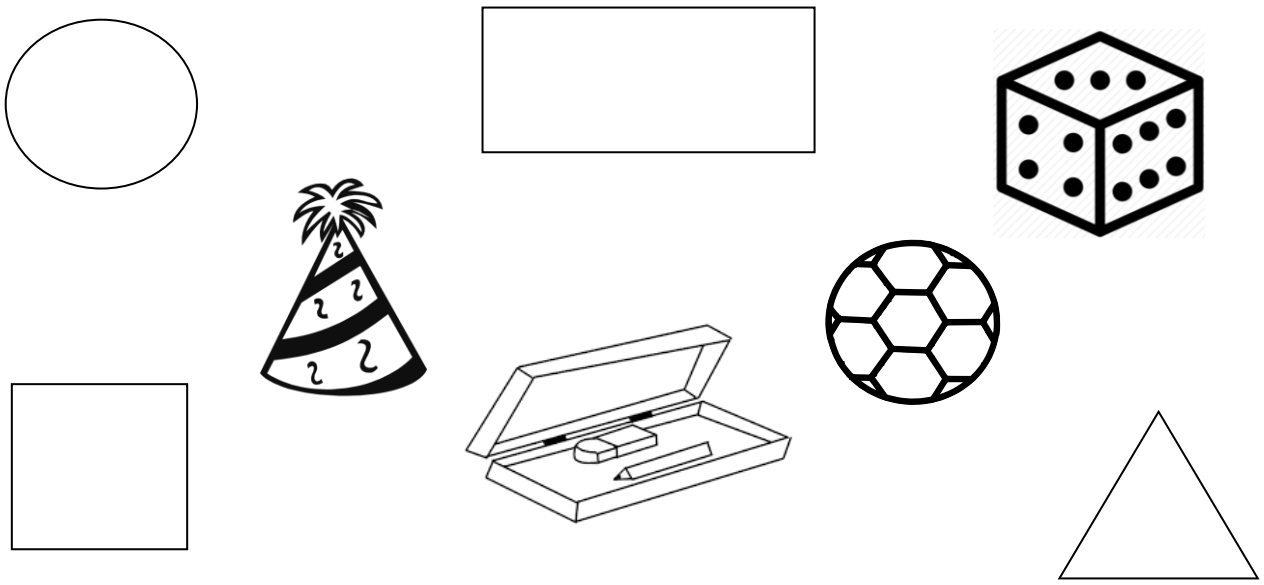

Colour the flat shapes.

Q.2 With the help of number line complete the addition.

2 + 4 = ☐

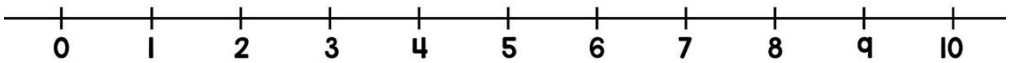

5 + 3 = ☐

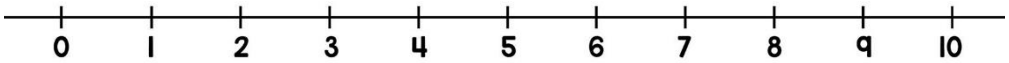

6 + 1 = ☐

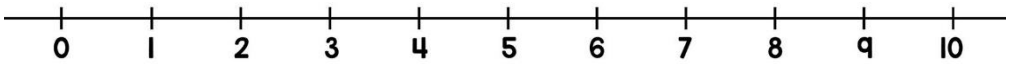

Q.3

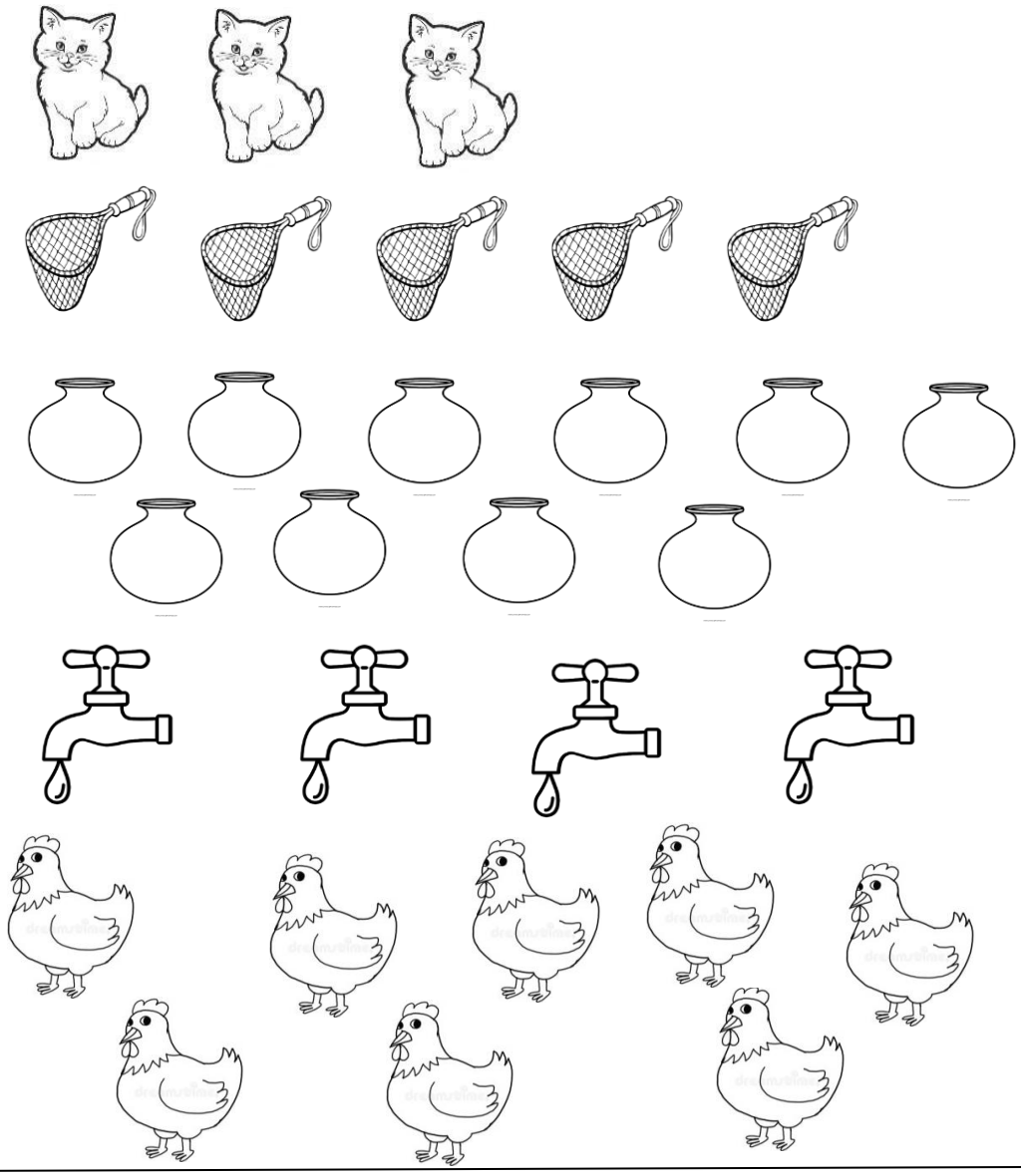

Recognise the pictures, count it and write the number names.

_____

_____

_____

_____

_____

Q. 4 With the help of the given numbers write ……

0	1	2	3	4	5	6	7	8	9	10

What comes before.

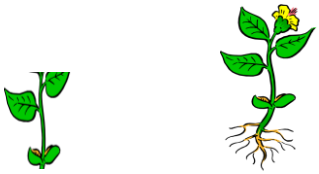

	8
	4

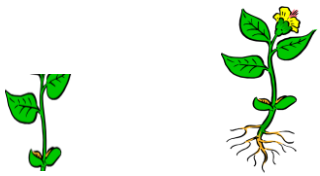

	6
	3

Q. 5 Say the number, draw the objects as per its value in the given box and write the number name.

6 _____

10 _____

2 _____

7 _____